Name _____

TFK THE BIG PICTURE GRAPHING

A GARDEN GRAPH

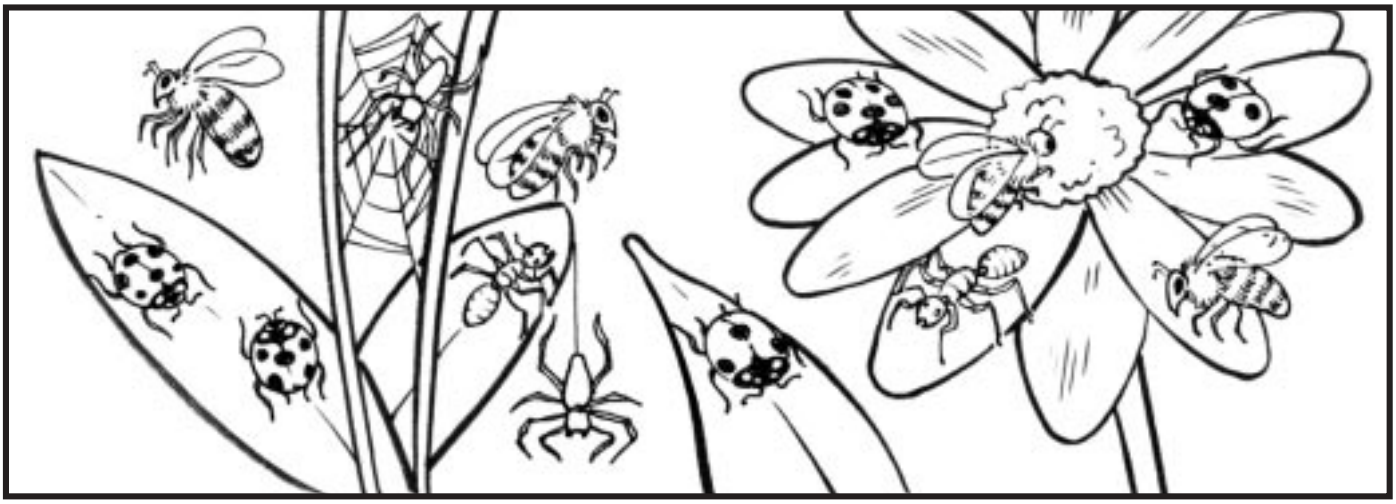

Look at what is in the garden. Count how many insects and arachnids you see. Color one box for each one. Now you have a bar graph.

ant	bee	ladybug	spider

Answer the questions below. Don't forget, a spider is <u>not</u> an insect.

1. How many spiders do you see? _____

2. How many insects are there in all? _____

Copyright © 2005 TIME FOR KIDS Big Picture Edition. This page may be photocopied for use with students.